Laws of gyroscopes/ 3-axis gyroscope

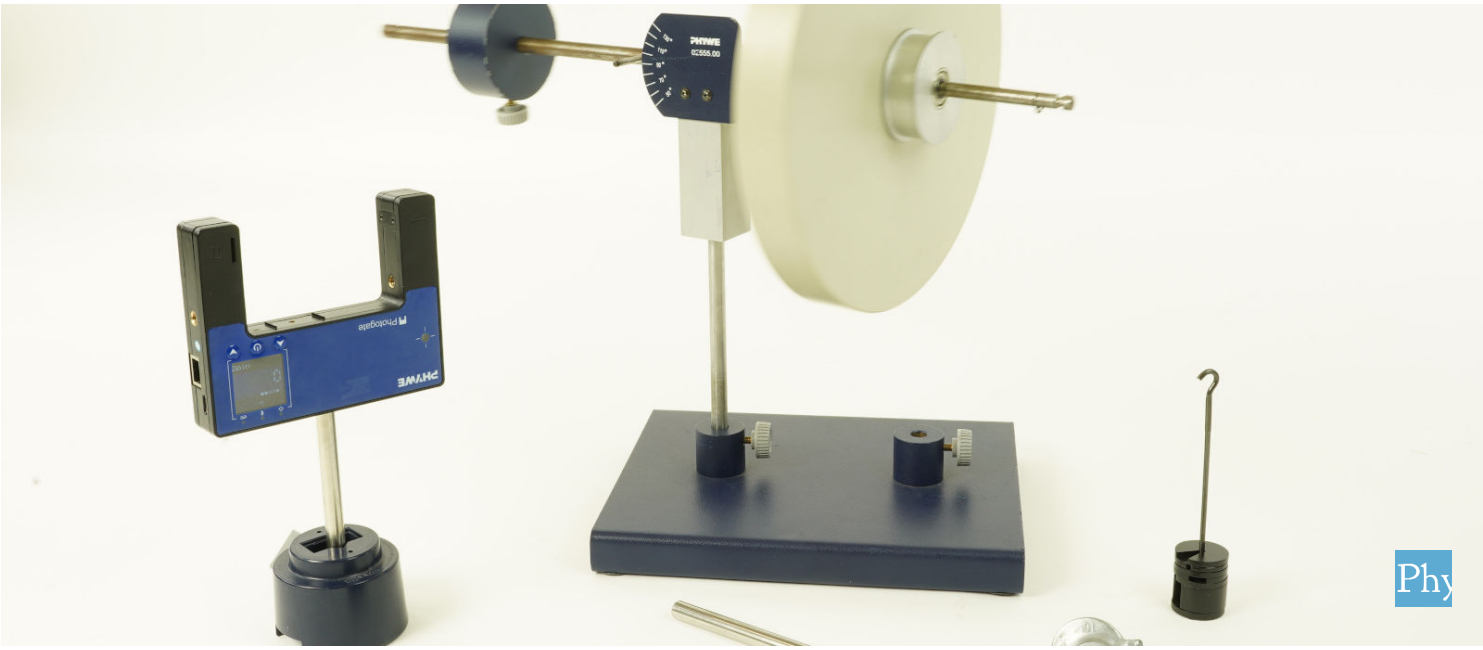

Physics	Mechanics	Circular motion & rotation

Difficulty level	Group size	Preparation time	Execution time
hard	-	45+ minutes	45+ minutes

This content can also be found online at:

https://www.curriculab.de/c/62fb351c462aec0003d91f46

Robert-Bosch-Breite 10
37079 Göttingen
Tel.: 0551 604 - 0
Fax: 0551 604 - 107
info@phywe.de
www.phywe.de

PHYWE

General information

Application

PHYWE

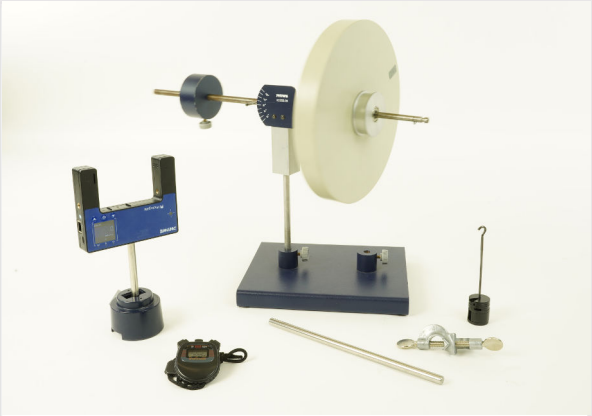

Fig.1: Experimental set-up

The moment of inertia and the angular acceleration are fundamental for the field of mechanics. As such it's understanding is very important for the study of this field. A gyroscop is effective tool to accomplish this.

PHYWE excellence in science

Robert-Bosch-Breite 10
37079 Göttingen

Tel.: 0551 604 - 0
Fax: 0551 604 - 107

info@phywe.de
www.phywe.de

Other information (1/2)

PHYWE

Prior knowledge

The prior knowledge for this experiment is found in the Theory section.

Main principle

The momentum of inertia of the gyroscope is investigated by measuring the angular acceleration caused by torques of different known values. In this experiment, two of the axes of the gyroscope are fixed. The relationship between the precession frequency and the gyro-frequency of the gyroscope with 3 free axes is examined for torques of different values applied to the axis of rotation. If the axis of rotation of the force-free gyroscope is slightly displaced, a nutation is induced. The nutation frequency will be investigated as a function of gyro-frequency.

Other information (2/2)

PHYWE

Learning objective

The goal of this experiment is to investigate the moment of inertia.

Tasks

1. Determination of the momentum of inertia of the gyroscope by measurement of the angular acceleration.
2. Determination of the momentum of inertia by measurement of the gyro-frequency and precession frequency. Investigation of the relationship between precession and gyrofrequency and its dependence on torque.
3. Investigation of the relationship between nutation frequency and gyro-frequency.

PHYWE excellence in science

Robert-Bosch-Breite 10
37079 Göttingen

Tel.: 0551 604 - 0
Fax: 0551 604 - 107

info@phywe.de
www.phywe.de

Theory (1/5)

PHYWE

Determination of the momentum of inertia of the gyroscope disk

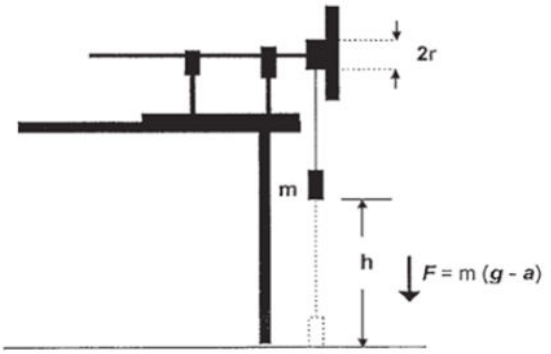

Fig. 2: Schematic representation of the experimental set-up to determine the momentum of inertia of the gyroscope disk

If the gyroscope disk is set to rotate by means of a falling mass m (Fig. 2), the following relation is valid for the angular acceleration:

$$\frac{d\omega_R}{dt} = \alpha = \frac{M}{I_P} \quad (1)$$

(ω_R = angular velocity; α = angular acceleration; I_P = polar momentum of inertia; $M = F \cdot r$ = torque)

Theory (2/5)

PHYWE

According to the law of action and reaction, the force which causes the torque is given by the following relation:

$$F = m \cdot (g - a) \quad (2)$$

(g terrestrial gravitational acceleration; a = trajectory acceleration)

The following relations are true for the trajectory acceleration a and the angular acceleration α:

$$a = \frac{2h}{t_F^2}; \alpha = \frac{a}{r} \quad (3)$$

(h = dropping height of the accelerating mass, t_F = falling time; r = radius of the thread drum). Introducing (2) and (3) into (1), one obtains:

$$t_F^2 = \frac{2I_P + 2mr^2}{mgr^2} \cdot h \quad (4)$$

In general, the following is valid for the momentum of inertia of a disk:

$$I_P = \frac{1}{2}MR^2 = \frac{\pi}{2} \cdot R^4 \cdot d \cdot \rho \quad (5)$$

PHYWE excellence in science
Robert-Bosch-Breite 10
37079 Göttingen
Tel.: 0551 604 - 0
Fax: 0551 604 - 107
info@phywe.de
www.phywe.de

Theory (3/5)

PHYWE

Determination of the precession frequency

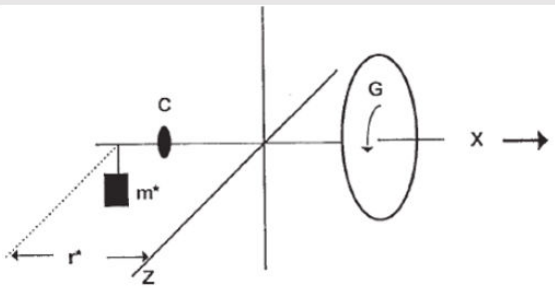

Fig. 3: Schematic representation of the gyroscope submitted to forces

Let the symmetrical gyroscope G in Fig. 3, which is suspended so as to be able to rotate around the 3 main axes, be in equilibrium in horizontal position with counterweight C. If the gyroscope is set to rotate around the x-axis, with an angular velocity ω the following is valid for the angular momentum L, which is constant in space and in time:

$$L = I_P \cdot \omega_R \quad (6)$$

Adding a supplementary mass m^* at the distance r^* from the support point induces a supplementary torque M^*, which is equal to the variation in time of the angular momentum and parallel to it.

Theory (4/5)

PHYWE

$$M^* = m^* \cdot gr^* = \frac{dL}{dt} \quad (7)$$

Due to the influence of the supplementary torque (which acts perpendicularly in this particular case), after a lapse of time dt, the angular momentum L will rotate by an angle dφ from its initial position (Fig. 4).

$$dL = Ld\phi \quad (8)$$

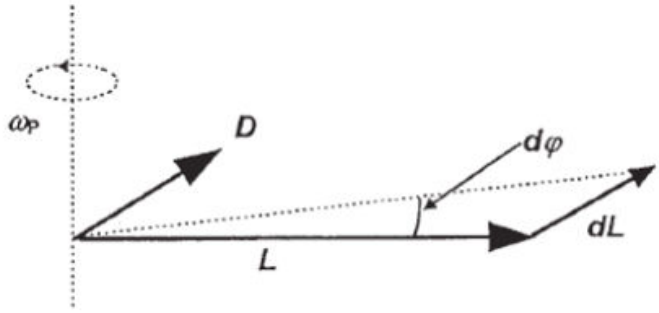

Fig. 4: Precession of the horizontal axis of the gyroscope

The gyroscope does not topple under the influence of the supplementary torque, but reacts perpendicularly to the force generated by this torque. The gyroscope, which now is submitted to gravitation, describes a so-called precession movement.

The angular velocity φ_P of the precession fulfills the relation:

$$\omega_P = \frac{d\phi}{dt} = \frac{dL}{Ldt} = \frac{dL}{I_P \cdot \omega_R dt} = \frac{m^* \cdot gr^*}{I_P \cdot \omega_R} \quad (9)$$

PHYWE excellence in science
Robert-Bosch-Breite 10
37079 Göttingen
Tel.: 0551 604 - 0
Fax: 0551 604 - 107
info@phywe.de
www.phywe.de

Theory (5/5)

PHYWE

Taking $\omega_P = 2\pi/t_P$ and $\omega_R = 2\pi/t_R$ one obtains:

$$\frac{1}{t_r} = \frac{m^* \cdot g r^*}{4\pi^2} \frac{1}{I_P} \cdot t_P \quad (10)$$

PHYWE excellence in science
Robert-Bosch-Breite 10
37079 Göttingen
Tel.: 0551 604 - 0
Fax: 0551 604 - 107
info@phywe.de
www.phywe.de

Equipment

Position	Material	Item No.	Quantity
1	Gyroscope with 3 axes	02555-00	1
2	Additional gyro-disk w. c-weight	02556-00	1
3	Digital stopwatch, 24 h, 1/100 s and 1 s	24025-00	1
4	Weight holder, 10 g	02204-01	1
5	Slotted weight, silver bronze, 10 g	02205-03	4
6	Slotted weight, silver bronze, 50 g	02206-03	1
7	Cobra SMARTsense Dual Photogate - Double light barrier 0 ... ∞ s (Bluetooth + USB)	12945-00	1
8	Fishing line, l. 5m	02089-01	1
9	Barrel base expert	02004-00	1
10	Measuring tape, l = 2 m	09936-00	1
11	Support rod, stainless steel, l = 250 mm, d = 10 mm	02031-00	1
12	Right angle boss-head clamp	37697-00	1

PHYWE excellence in science

Robert-Bosch-Breite 10
37079 Göttingen

Tel.: 0551 604 - 0
Fax: 0551 604 - 107

info@phywe.de
www.phywe.de

PHYWE

Setup and Procedure

Setup and Procedure (1/2)

PHYWE

The experimental set-up is shown in Fig 1:

- To start with, the polar momentum of inertia I_p of the gyroscope disk must be determined. For this, the gyroscope is fixed with its axis directed horizontally and positioned on the experimenting table in such a way that the thread drum projects over the edge of the table (Fig. 2). The thread is wound around the drum and the accelerating mass m (m = 60 g; plate with 5 slotted weights) is fastened to the free end of the thread. Several experiments are carried out for different drop heights h of the accelerating mass, from which the corresponding average falling time t_F from the moment the gyroscope disk is released until the mass touches the floor is determined. The diagram of t_F^2 versus h is plotted and the moment of inertia of the gyroscope disk is determined from the slope of the straight line (Fig. 5).

PHYWE excellence in science

Robert-Bosch-Breite 10
37079 Göttingen

Tel.: 0551 604 - 0
Fax: 0551 604 - 107

info@phywe.de
www.phywe.de

Setup and Procedure (2/2)

PHYWE

- The gyroscope, on which no forces act, and which can move freely around its 3 axes, is wound up and the duration t_R of one revolution (rotation frequency) is determined by measure of the light barrier in the measurement mode "running time", with the axis of the gyroscope lying horizontally. Immediately after this, a mass m* = 30 g is hung at a distance r* = 27 cm into the groove at the longer end of the gyroscope axis. The duration of half a precession rotation $t_P/2$ must now be determined with a manual stopwatch (this value must be multiplied by two for the evaluation). The mass is then removed, so the gyroscope axis can regain immobility, and t_R can be determined again. The inverse of the average value from both measurements of t_R is entered into a diagram above precession time t_P.In the same way, the other measurement points are recorded for decreasing number of gyroscope rotations. The slope of the resulting straight line allows to calculate the momentum of inertia of the gyroscope disk (Fig. 6).
- If a slight lateral blow is given against the axis of the rotating gyroscope on which no forces are acting, the gyroscope starts describing a nutation movement. The duration of one nutation t_R is determined with the manual stopwatch and this is plotted against the duration of one revolution t_R,which is again determined by measurement of the light barrier (Fig. 7).

PHYWE

Evaluation

PHYWE excellence in science

Robert-Bosch-Breite 10
37079 Göttingen

Tel.: 0551 604 - 0
Fax: 0551 604 - 107

info@phywe.de
www.phywe.de

Task 1

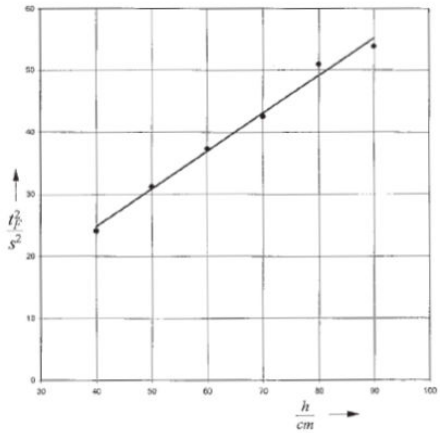

Fig. 5: Determination of the momentum of inertia from the slope of straight line t_F^2 = f(h).

PHYWE

From the slope of the straight line t_F^2 = f(h) from Fig. 5, one obtains the following value for the momentum of inertia of the gyroscope disk:

$$I_P = (8.83 \pm 0.15) \cdot 10^{-3}$$

Taking the corresponding values for the radius R and the thickness d of the circular disk, and the specific weight of plastic ρ = 0.9 g/cm³, one obtains from (4):

$$I_P = 8.91 \cdot 10^{-3}$$

Task 2

PHYWE

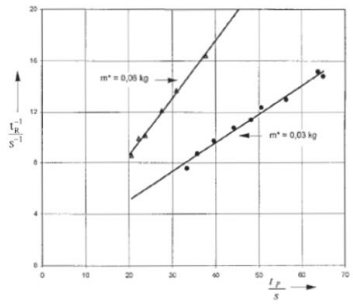

Fig. 6: Determination of the momentum of inertia from the slope of straight line $1/t_R = f(t_P)$.

According to (10), Fig. 6 shows the linear relation between the inverse of the duration of a revolution t_R of the gyroscope disk and the duration of a precession revolution t_P for two different masses m*.The slopes of the straight lines allow calculating the values of the momentum of inertia, for which one obtains:

$I_P = (8.89 \pm 0.15)$kgm² for m* = 0.03 kg and $I_P = (9.29 \pm 0.17)$ kgm² for m* = 0.06 kg.

The double value of the torquecauses the doubling of the precession frequency. If m* is hung into the forward groove of the gyroscope axis, or if the direction of rotation of the disk is inverted, the direction of rotation of the precession is also inverted. If the supplementary disk identical to the gyroscope disk is used too, and both are caused to rotate in opposite directions, no precession will occur when a torque is applied.

PHYWE excellence in science

Robert-Bosch-Breite 10
37079 Göttingen

Tel.: 0551 604 - 0
Fax: 0551 604 - 107

info@phywe.de
www.phywe.de

Task 3

PHYWE

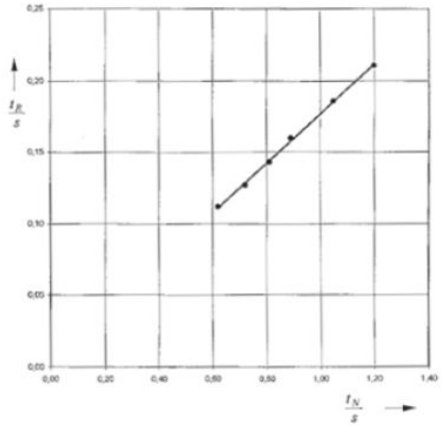

Fig. 7: Nutation time as a function of time for one revolution.

Fig. 7 represents the relation

$$\omega_N = k\omega_R; t_R = kt_N \quad (11)$$

between the nutation frequency ω_N and rotation frequency ω_R.The constant k depends on the different moments of inertia relative to the principal axes of rotation.

PHYWE excellence in science
Robert-Bosch-Breite 10
37079 Göttingen
Tel.: 0551 604 - 0
Fax: 0551 604 - 107
info@phywe.de
www.phywe.de